1.

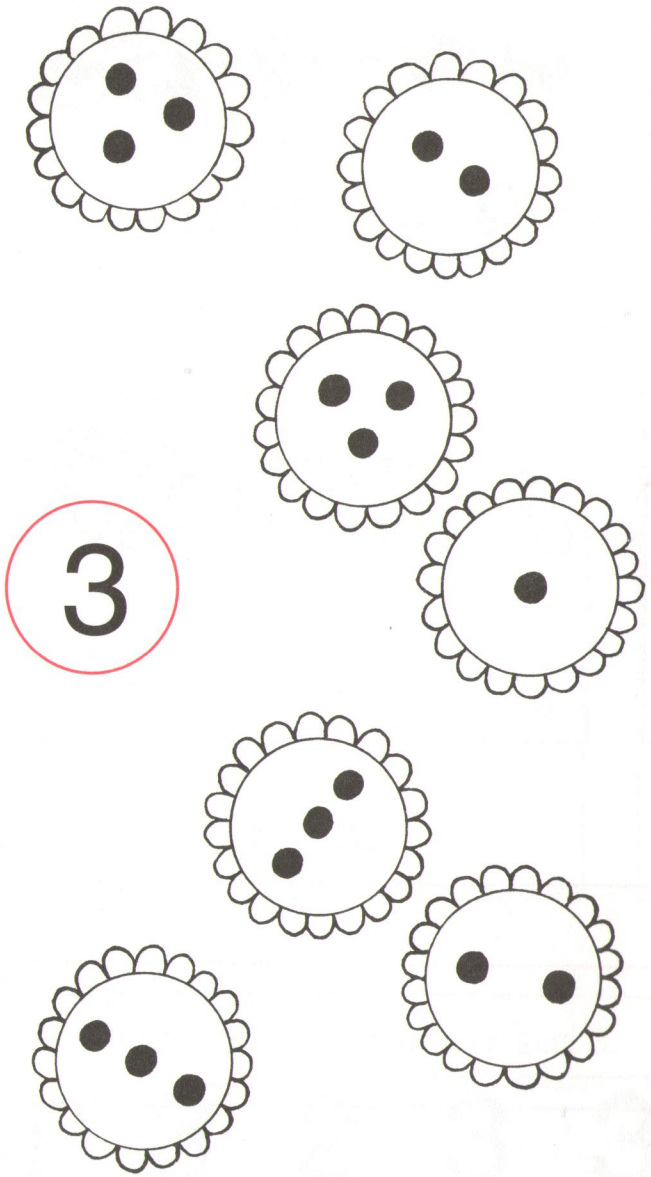

Spoj čarou, co patří k číslici 3.

2. Přečti příklad a vypočítej.

2 + 1 = 3

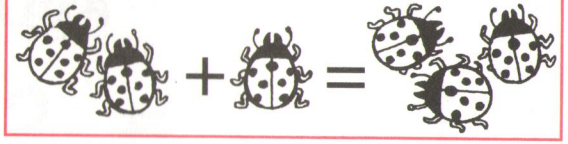

1 + 1 =

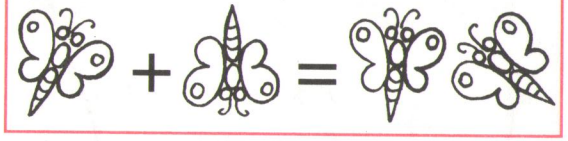

1 + 1 =

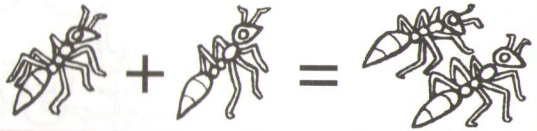

2 + 1 =

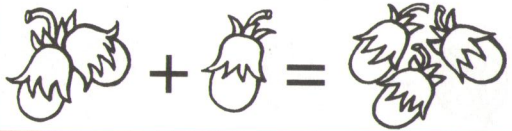

1 + 2 =

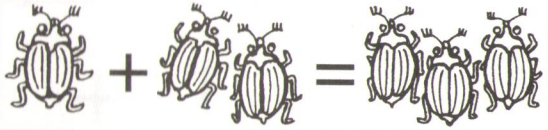

1 + 1 =

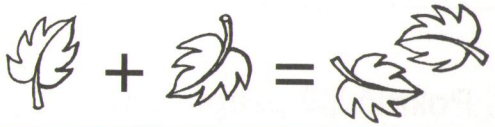

2 + 1 =

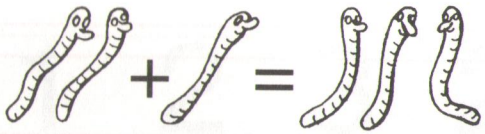

1 + 2 =

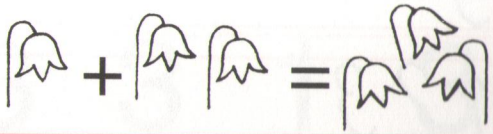